Name: _____ Grade: _____

Revision exercises: Representing 3-digit numbers using number strips (MATHS)

I write the correct numeral in each box.

Example:

(a)

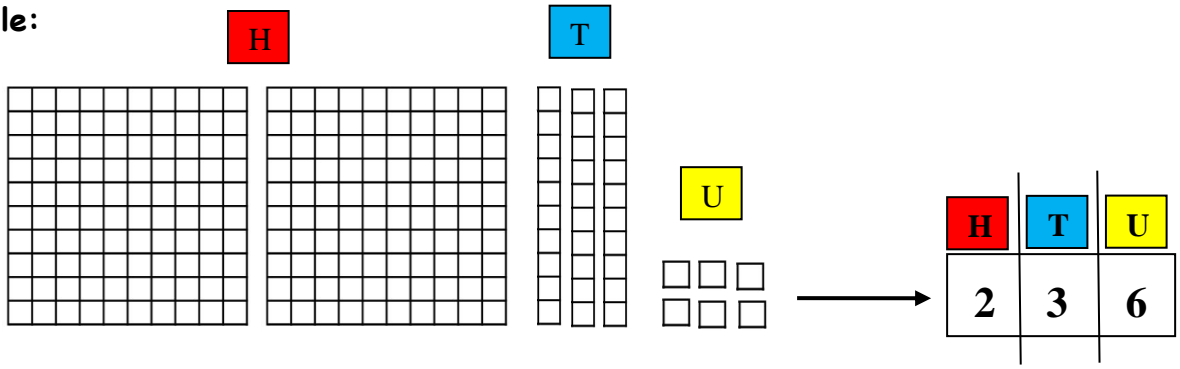

(b)

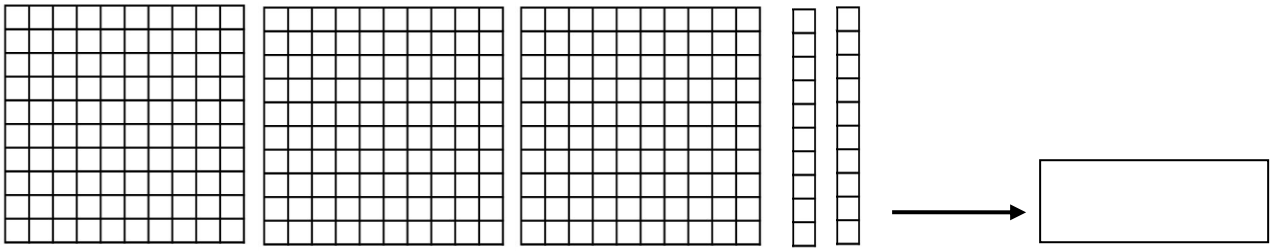

(c)

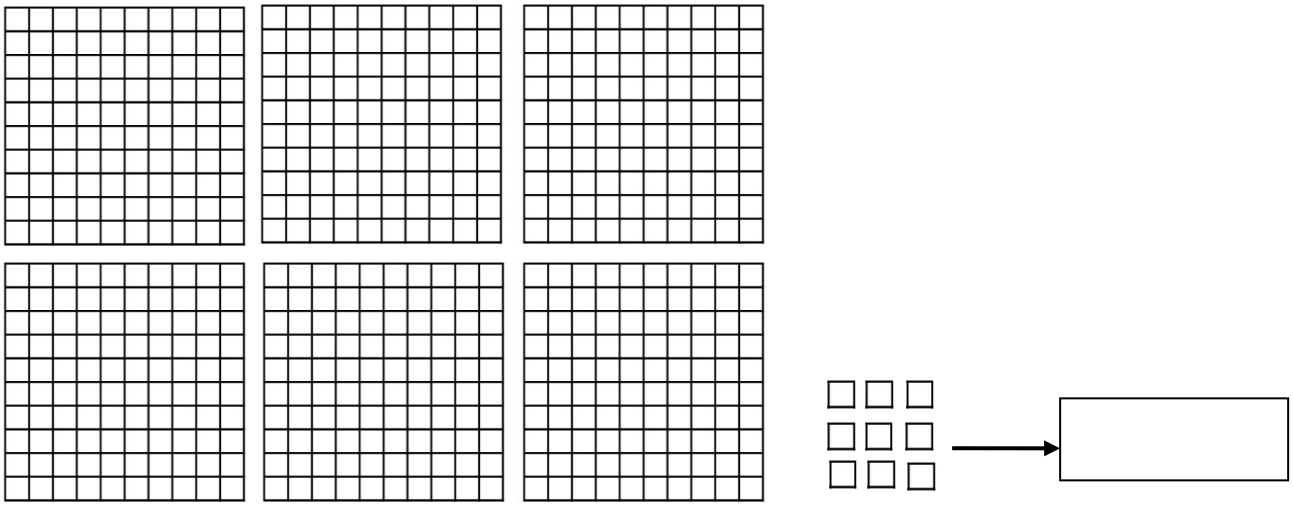

(d)

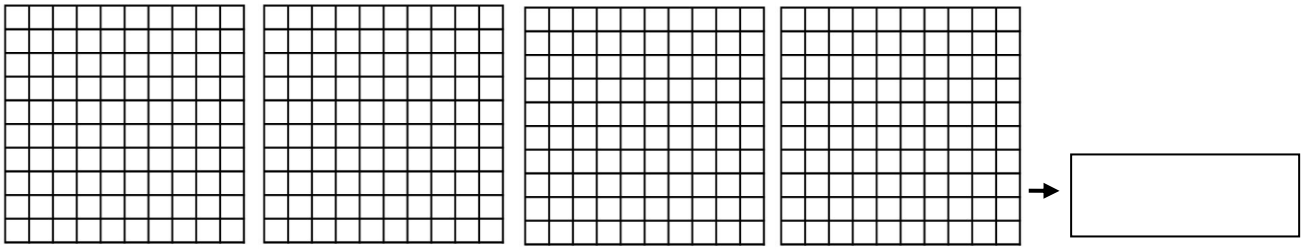

(e)

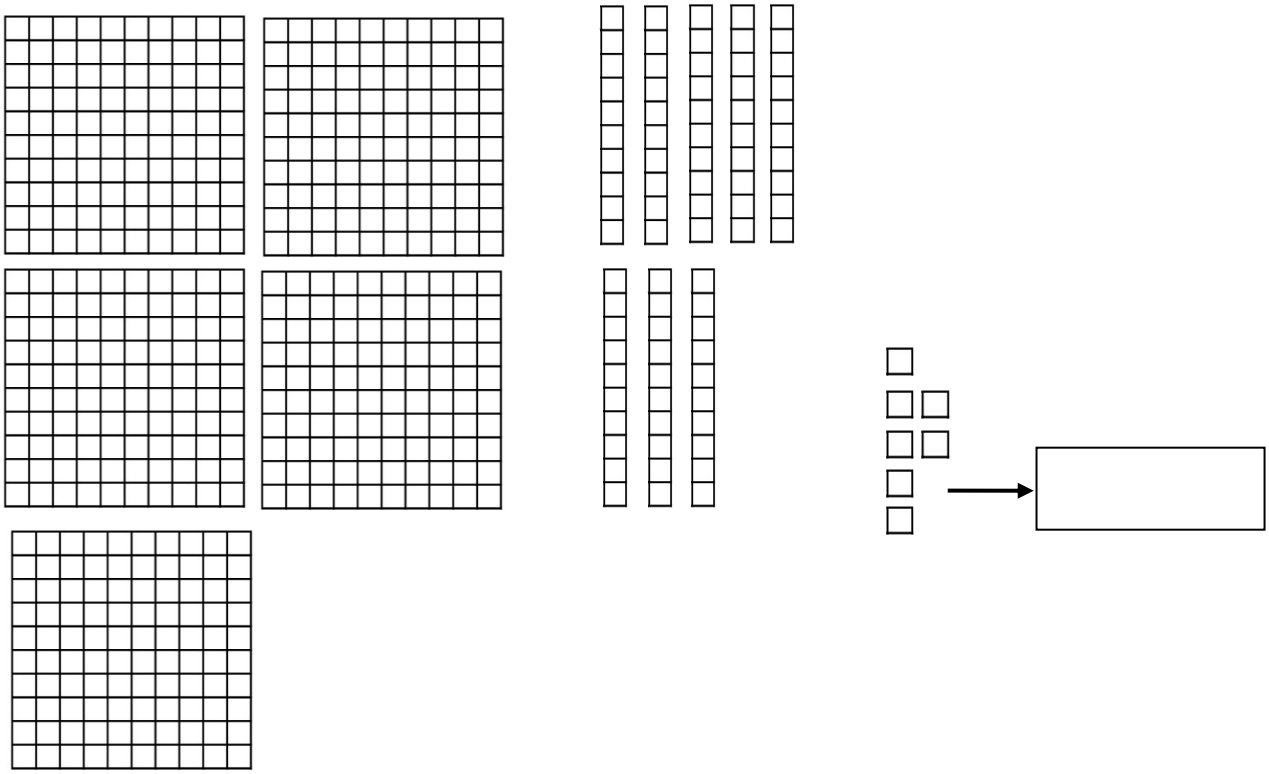

(f)

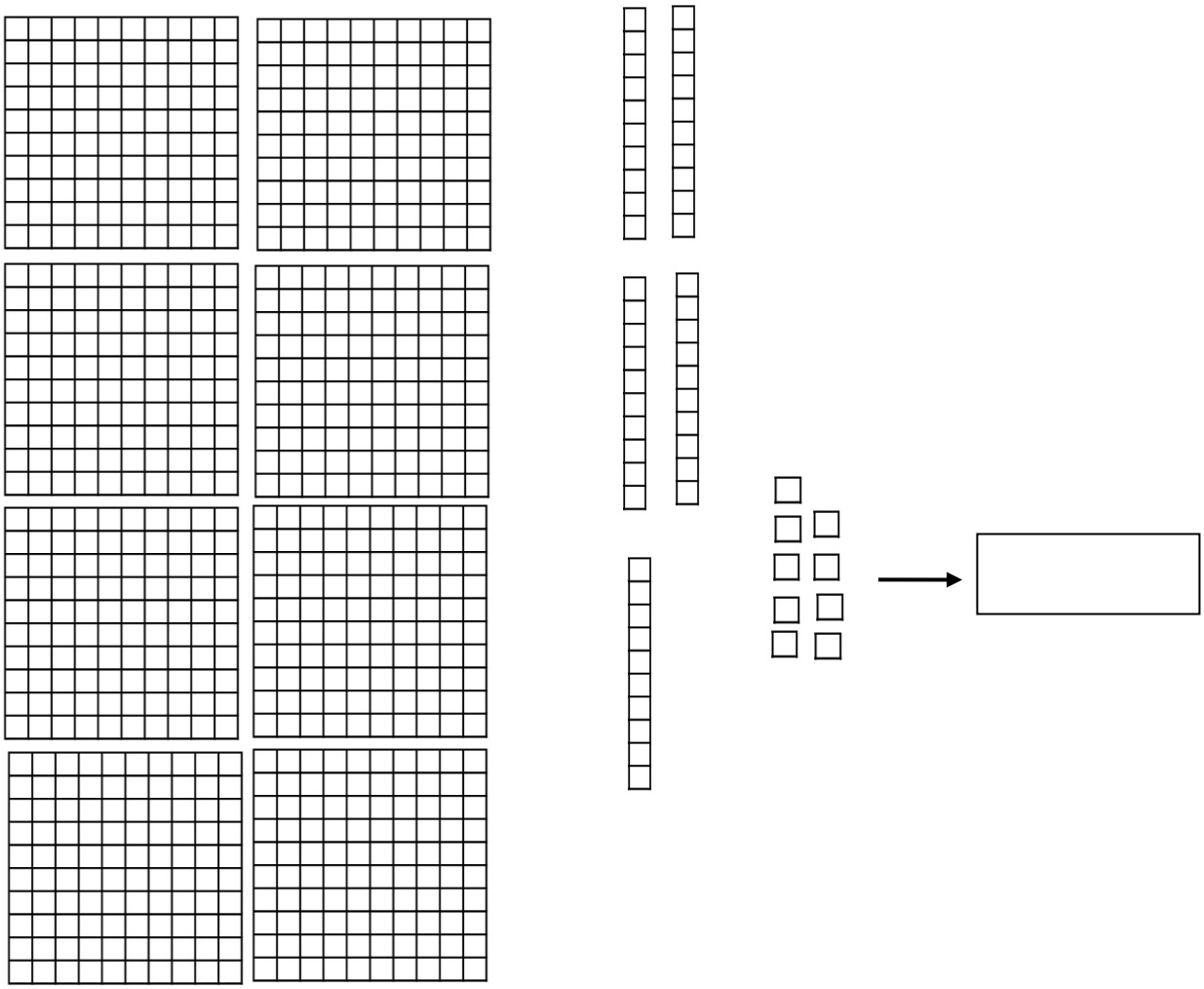